Day 15 Dec 2020

Chapter - 16

Geometry

Q1. Measure the following angles with the help of protector.

(i)

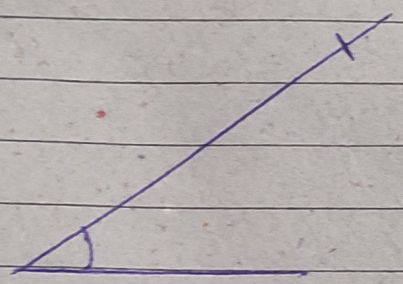

Ans. 35°

(ii)

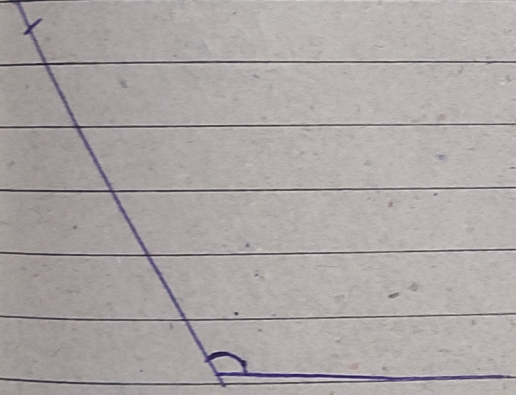

Ans 120°

(iii)

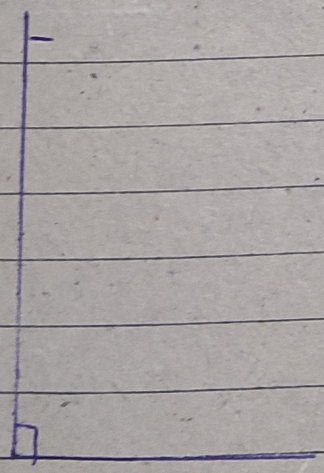

Ans 90°

(iv)

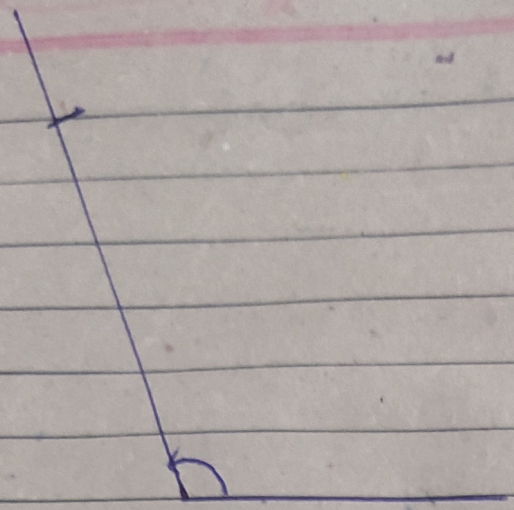

Ans 110°

(v)

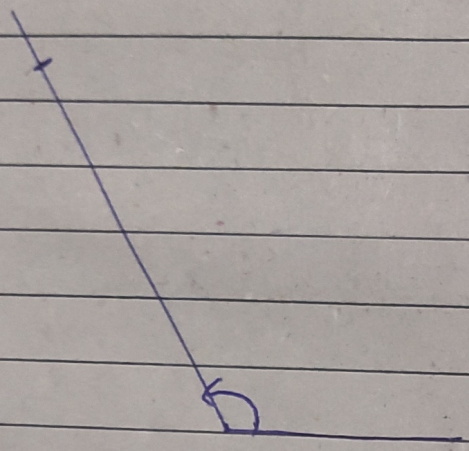

Ans 120°

(vi)

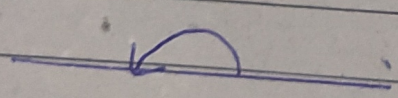

Ans 180°

Q2. Draw the following angles with the help of protector.

(i) 20°

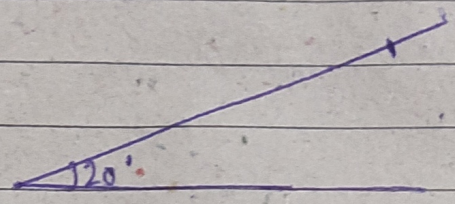

(ii)

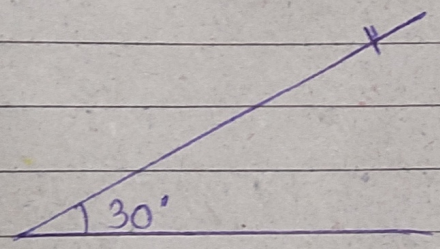

(iii)

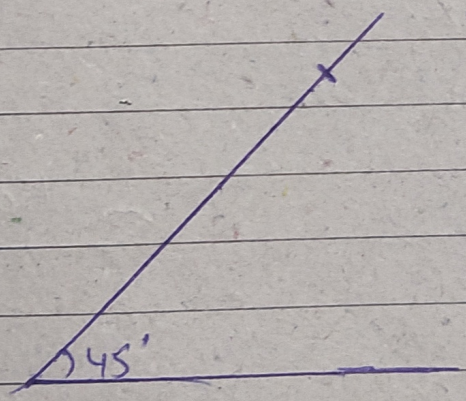

(iv) 60°

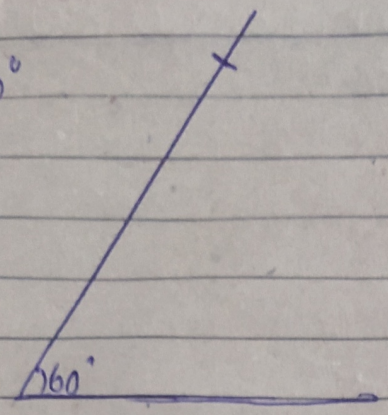

(v)

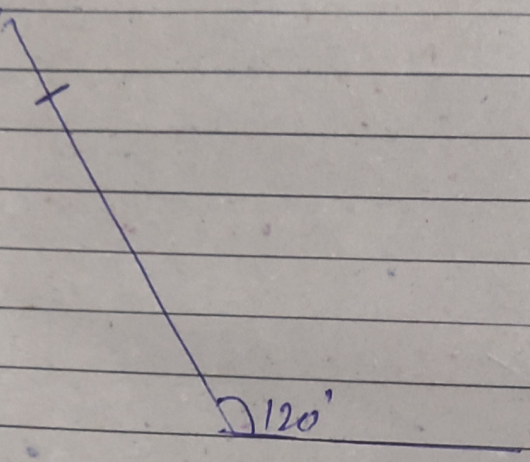

120°

(vi) 150°

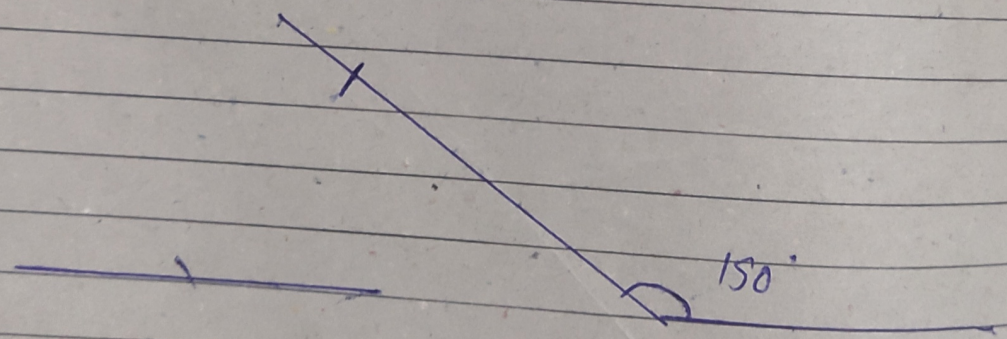

(vii) 15°

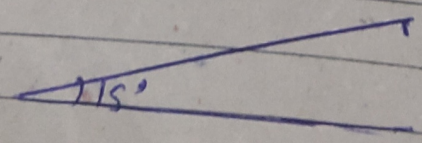